# AP Physics C Summer Assignment

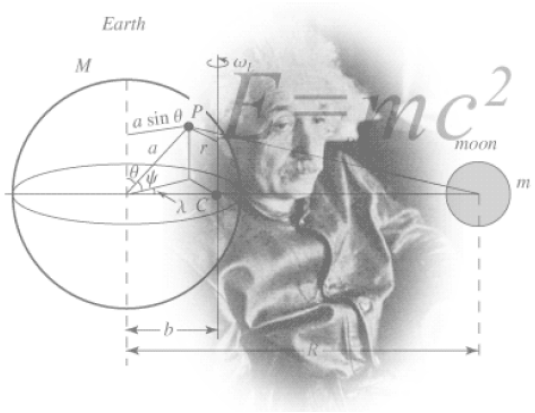


Welcome to AP Physics C! It is a college level physics course that is fun, interesting and challenging on a level you've not yet experienced. This summer assignment will review all of the prerequisite knowledge expected of you. There are 8 parts to this assignment. It is quantity not the difficulty of the problems that has the potential to overwhelm, so do it over an extended period of time. By taking the time to review and understand all parts of this assignment, you will help yourself acclimate to the rigor and pacing of AP Physics C. Use the book if you need to, but really this is all stuff you already know how to do (basic math skills). It is VERY important that this assignment be completed ***individually***. It will be a total waste of your time to copy the assignment from a friend. The summer assignment will be due the first day of class. Good luck! ☺

***Part 1: Scientific Notation and Dimensional Analysis***

Many numbers in physics will be provided in scientific notation. You need to be able read and simplify scientific notation. (**This section is to be completed without calculators…all work should be done by hand.)** Get used to no calculator! All multiple choice portions of tests will be completed without a calculator.

Express the following the numbers in scientific notation. Keep the same unit as provided. ALL answers in physics need their appropriate unit to be correct.

1. 7,640,000 kg

2. 8327.2 s

3. 0.000000003 m

4. 0.0093 km/s

Often times multiple numbers in a problem contain scientific notation and will need to be reduced by hand. Before you practice, remember the rules for exponents.

When numbers are multiplied together, you _____ the exponents and _____ the bases.

When numbers are divided, you _____ the exponents and _____ the bases.

When an exponent is raised to another exponent, you _____ the exponents and _____ the base.

Using the three rules from above, simplify the following numbers in proper scientific notation:

5. $(3x10^{6})\cdot(2x10^{4})$ =

6. $(1.2x10^{4}) / (6x10^{-2})$ =

7. $(4x10^{8})\cdot(5x10^{-3})$ =

8. $(7x10^{3})^{2}$ =

9. $(8x10^{3}) / (2x10^{5})$ =

10. $(2x10^{-3})^{3}$ =

Fill in the power and the symbol for the following unit prefixes. Look them up as necessary. These should be **memorized** for next year. Kilo- has been completed as an example.

| Prefix | Power | Symbol |
|---|---|---|
| Giga- | | |
| Mega- | | |
| Kilo- | $10^3$ | k |
| Centi- | | |
| Milli- | | |
| Micro- | | |
| Nano- | | |
| Pico- | | |

Not only is it important to know what the prefixes mean, it is also vital that you can convert between metric units. If there is no prefix in front of a unit, it is the base unit which has $10^0$ for its power, or just simply "1". Remember if there is an exponent on the unit, the conversion should be raised to the same exponent as well.

Convert the following numbers into the specified unit. Use scientific notation when appropriate.

1. 24 g = _____ kg
2. 94.1 MHz = _____ Hz
3. 6 Gb = _____ kb
4. 640 nm = _____ m
5. 3.2 $m^2$ = _____ $cm^2$
6. 40 $mm^3$ = _____ $m^3$
7. 1 $g/cm^3$ = _____ $kg/m^3$
8. 20 m/s = _____ km/hr

For the remaining scientific notation problems you may use your calculator. It is important that you know how to use your calculator for scientific notation. The easiest method is to use the "EE" button. An example is included below to show you how to use the "EE" button.

Ex: $7.8\text{x}10^{-6}$ would be entered as 7.8"EE"-6

9. $(3.67\text{x}10^{3})(8.91\text{x}10^{-6})$ =
10. $(5.32\text{x}10^{-2})(4.87\text{x}10^{-4})$ =
11. $(9.2\text{x}10^{6}) / (3.6\text{x}10^{12})$ =
12. $(6.12\text{x}10^{-3})^3$

***Part 2: Geometry***

Calculate the area of the following shapes. It may be necessary to break up the figure into common shapes.

1.

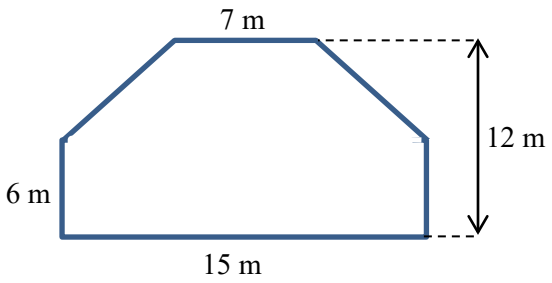


Area = _____

2.

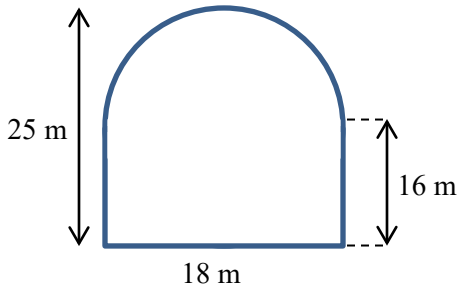


Area = _____

Calculate the unknown angle values for questions 3-6.

3.

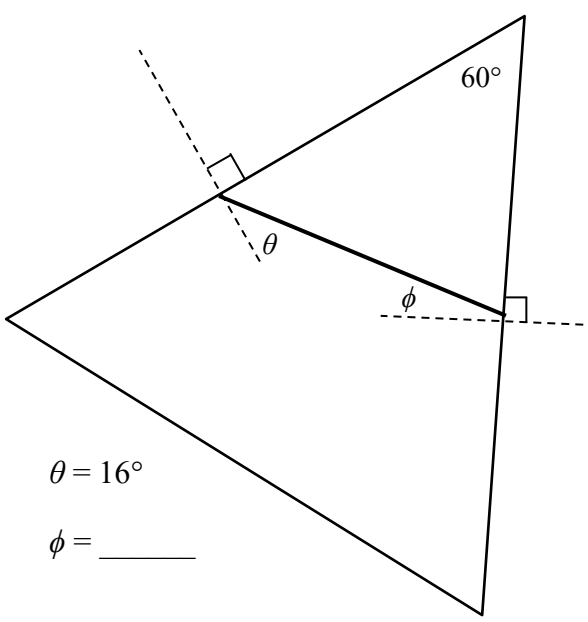


$\theta = 16°$

$\phi =$ _____

4.

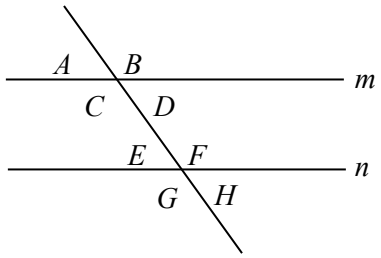


Lines $m$ and $n$ are parallel.

$A = 75°$ $B =$ _____ $C =$ _____ $D =$ _____

$E =$ _____ $F =$ _____ $G =$ _____ $H =$ _____

5.

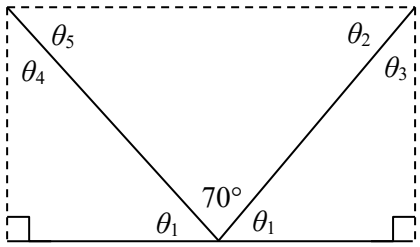


$\theta_1 =$ _____

$\theta_2 =$ _____

$\theta_3 =$ _____

$\theta_4 =$ _____

$\theta_5 =$ _____

6.

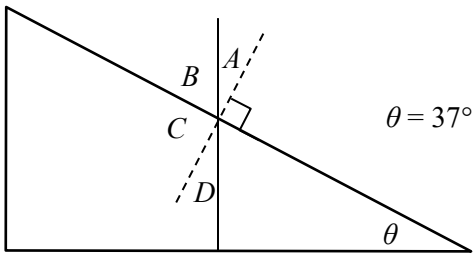


$\theta = 37°$

$A =$ _____ $B =$ _____

$C =$ _____ $D =$ _____

***Part 4: Trigonometry***

Write the formulas for each one of the following trigonometric functions. Remember SOHCAHTOA!

$\sin\theta =$ $\cos\theta =$ $\tan\theta =$

Calculate the following unknowns using trigonometry. Use a calculator, but show all of your work. Please include appropriate units with all answers. (Watch the unit prefixes!)

1.

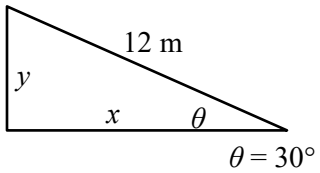


$y =$ _____

$x =$ _____

2.

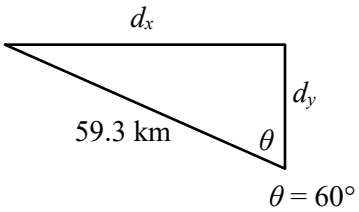


$d_x =$ _____

$d_y =$ _____

3.

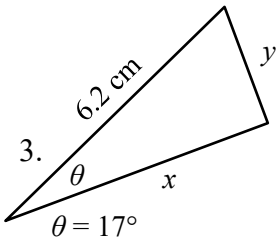


$x =$ _____

$y =$ _____

4.

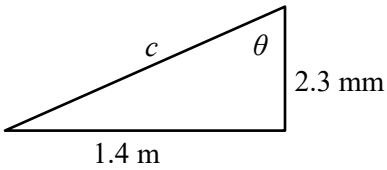


$c =$ _____

$\theta =$ _____

5.

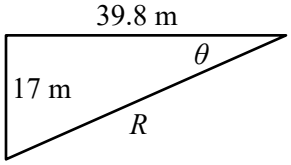


$R =$ _____

$\theta =$ _____

6.

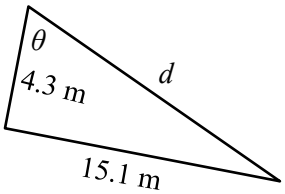


$d =$ _____

$\theta =$ _____

7.

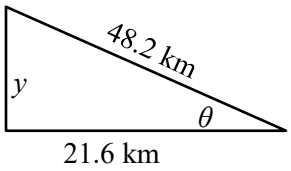


$y =$ _____

$\theta =$ _____

8.

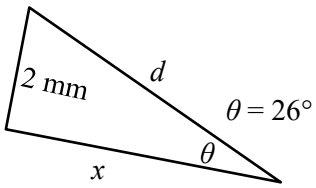


$x =$ _____

$d =$ _____

9.

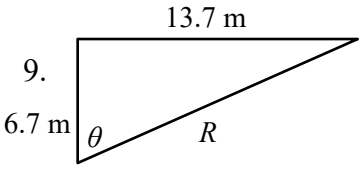


$R =$ _____

$\theta =$ _____

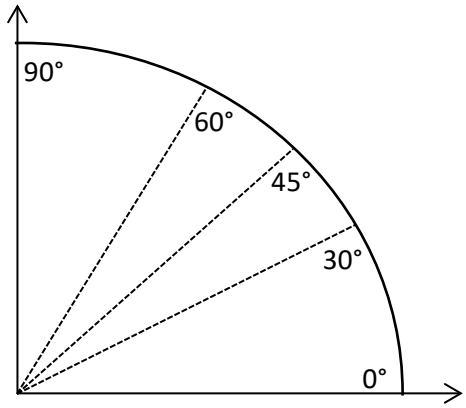

You will need to be familiar with trigonometric values for a few common angles. Memorizing this diagram in degrees or the chart below will be very beneficial for next year. How the diagram works is the cosine of the angle is the x-coordinate and the sine of the angle is the y-coordinate for the ordered pair. Write the ordered pair (in fraction form) for each of the angles shown in the table below

| $\theta$ | $\cos\theta$ | $\sin\theta$ |
|---|---|---|
| 0° | | |
| 30° | | |
| 45° | | |
| 60° | | |
| 90° | | |

Refer to your completed chart to answer the following questions.

10. At what angle is sine at a maximum?

11. At what angle is sine at a minimum?

12. At what angle is cosine at a minimum?

13. At what angle is cosine at a maximum?

14. At what angle are the sine and cosine equivalent?

15. As the angle increases in the first quadrant, what happens to the cosine of the angle?

16. As the angle increases in the first quadrant, what happens to the sine of the angle?

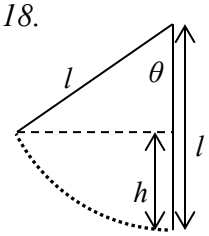

*Use the figure below to answer problems 17 and 18.*

17. Find an expression for $h$ in terms of $l$ and $\theta$.

18. What is the value of $h$ if $l = 6$ m and $\theta = 40°$?

## *Part 5: Algebra*

Solve the following (almost all of these are extremely **easy** – it is *important* for you to work *independently*). Units on the numbers are included because they are essential to the concepts, however they do not have any *effect* on the actual numbers you are putting into the equations. In other words, the units do not change how you do the algebra. Show every step for every problem, including writing the original equation, all algebraic manipulations, and substitution! You should practice doing all algebra *before* substituting numbers in for variables.

***Section I:*** *For problems 1-5, use the three equations below:*

$$v_f = v_0 + at$$

$$x_f = x_0 + v_0 t + \frac{1}{2}at^2$$

$$v_f^2 = v_0^2 + 2a(x_f - x_0)$$

1. Using equation (1) solve for $t$ given that $v_0 = 5$ m/s, $v_f = 25$ m/s, and $a = 10$ m/s$^2$.

2. Given $v_0 = 0$ m/s, $x_0 = 0$ m, $v_f = 40$ m/s and $t = 10$ s, use a combination of equations together to find $x_f$.

3. $a = 10$ m/s$^2$, $x_0 = 0$ m, $x_f = 120$ m, and $v_0 = 20$ m/s. Use the second equation to find $t$.

4. $v_f = - v_0$ and $a = 2$ m/s$^2$. Use the first equation to find $t / 2$.

5. How does each equation simplify when $a = 0$ m/s$^2$ and $x_0 = 0$ m?

***Section II:*** *For problems 6 – 11, use the four equations below.*

$$\Sigma F = ma$$

$$f_k = \mu_k N$$

$$f_s \leq \mu_s N$$

$$F_s = -kx$$

6. If $\Sigma F = 10$ N and $a = 1$ m/s$^2$, find $m$ using the first equation.

7. Given $\Sigma F = f_k$ , $m = 250$ kg, $\mu_k = 0.2$, and $N = 10m$, find $a$.

8. $\Sigma F = T - 10m$, but $a = 0$ m/s$^2$. Use the first equation to find $m$ in terms of $T$.

9. Given the following values, determine if the third equation is valid. $\Sigma F = f_s$ , $m = 90$ kg, and $a = 2$ m/s$^2$. Also, $\mu_s = 0.1$, and $N = 5$ N.

10. Use the first equation in Section I, the first equation in Section II and the givens below, find $\Sigma F$. $m = 12$ kg, $v_0 = 15$ m/s, $v_f = 5$ m/s, and $t = 12$ s.

11. Use the last equation to solve for $F_s$ if $k = 900$ N/m and $x = 0.15$ m.

***Section III:*** *For problems 12, 13, and 14 use the two equations below.*

$$a = \frac{v^2}{r}$$

$$\tau = rF\sin\theta$$

12. Given that $v$ is 5 m/s and $r$ is 2 meters, find $a$.

13. Originally, $a = 12$ m/s$^2$, then $r$ is doubled. Find the new value for $a$.

14. Use the second equation to find $\theta$ when $\tau = 4$ Nm, $r = 2$ m, and $F = 10$ N.

***Section IV****: For problems 15 – 22, use the equations below.*

$$K = \frac{1}{2}mv^2$$

$$\Delta U_g = mgh$$

$$W = F(\Delta x)\cos\theta$$

$$U_s = \frac{1}{2}kx^2$$

$$P = \frac{W}{t}$$

$$P = Fv_{avg}\cos\theta$$

15. Use the first equation to solve for $K$ if $m = 12$ kg and $v = 2$ m/s.

16. If $\Delta U_g = 10$ J, $m = 10$ kg, and $g = 9.8$ m/s$^2$, find $h$ using the second equation.

17. $K = \Delta U_g$, $g = 9.8$ m/s$^2$, and $h = 10$ m. Find $v$.

18. The third equation can be used to find $W$ if you know that $F$ is 10 N, $\Delta x$ is 12 m, and $\theta$ is 180°.

19. Use the value for $W$ you found in the previous question to find $P$ if $t = 2$ s. Which equation do you need for this?

20. Given $U_s = 12$ joules, and $x = 0.5$ m, find $k$ using the fourth equation.

21. For the same value of $x$ as given in problem 20 and the $k$ value you just found, use the last equation in Section II to find $F_s$.

22. For $P = 2100$ W, $F = 30$ N, and $\theta = 0°$, find $v_{avg}$ using the last equation in this section.

***Section V:*** *For problems 23 – 25, use the equations below.*

$$p = mv$$

$$F\Delta t = \Delta p$$

$$\Delta p = m\Delta v$$

23. $p$ is 12 kgm/s and $m$ is 25 kg. Find $v$ using the first equation.

24. "Δ" means "final state minus initial state". So, $\Delta v$ means $v_f - v_i$ and $\Delta p$ means $p_f - p_i$. Find $v_f$ using the third equation if $p_f = 50$ kgm/s, $m = 12$ kg, and $v_i$ and $p_i$ are both zero.

25. Use the second and third equation together to find $v_i$ if $v_f = 0$ m/s, $m = 95$ kg, $F = 6000$ N, and $\Delta t = 0.2$ s.

***Section VI****: For problems 26 – 28 use the three equations below.*

$$T_s = 2\pi\sqrt{\frac{m}{k}}$$

$$T_p = 2\pi\sqrt{\frac{l}{g}}$$

$$T = \frac{1}{f}$$

26. $T_p$ is 1 second and $g$ is 9.8 m/s$^2$. Find $l$ using the second equation.

27. $m = 8$ kg and $T_s = 0.75$ s. Solve for $k$.

28. Given that $T_p = T$, $g = 9.8$ m/s$^2$, and that $l = 2$ m, find $f$ (the units for $f$ are Hertz).

***Section VII****: For problems 29 – 32, use the equations below.*

$$F_g = -\frac{GMm}{r^2}$$

$$U_g = -\frac{GMm}{r}$$

29. Find $F_g$ if $G = 6.67 \times 10^{-11}$ m$^3$ kg$^{-1}$ s$^{-2}$, $M = 2.6 \times 10^{23}$ kg, $m = 1200$ kg, and $r = 2000$ m.

30. What is $r$ if $U_g = -7200$ J, $G = 6.67 \times 10^{-11}$ m$^3$ kg$^{-1}$ s$^{-2}$, $M = 2.6 \times 10^{23}$ kg, and $m = 1200$ kg?

31. Use the first equation in Section IV for this problem. $K = -U_g$, $G = 6.67 \times 10^{-11}$ m$^3$ kg$^{-1}$ s$^{-2}$, and $M = 3.2 \times 10^{23}$ kg. Find $v$ in terms of $r$.

32. Using the first equation above, describe how $F_g$ changes if $r$ doubles.

GOOD JOB! That wasn't so bad was it? *Trust me*… the blood, sweat, and tears it took to get through all of those problems will make everything later on a lot easier. Think about it as an investment with a guaranteed return.

### *Part 6: Scalars and Vectors*

Hooray for the Internet! Watch the following two videos:

http://www.khanacademy.org/science/physics/v/introduction-to-vectors-and-scalars

http://www.khanacademy.org/science/physics/v/visualizing-vectors-in-2-dimensions

For each video, summarize the content Mr. Khan is presenting in three sentences. Then, write at least one question per video on something you didn't understand or on a possible extension of the elementary concepts he presents here.

After watching the videos (potentially more than once if necessary!), solve for the resultant vector given the two components. *Hint: Use Pythagorean Theorem to find the hypotenuse, then use inverse tangent to solve for the angle.

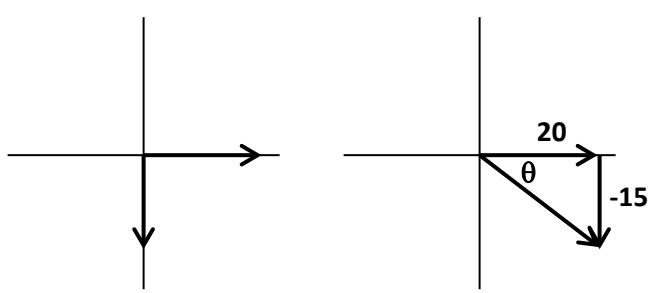

Example: ***x*** = 20, ***y*** = -15

$$R^2 = x^2 + y^2 \qquad \tan\theta = \frac{opp}{adj}$$

$$R = \sqrt{x^2 + y^2} \qquad \theta = \tan^{-1}\left(\frac{opp}{adj}\right)$$

$$R = \sqrt{20^2 + 15^2} \qquad \theta = \tan^{-1}\left(\frac{y}{x}\right)$$

$$R = 25$$

$$\theta = \tan^{-1}\left(\frac{-15}{20}\right) = -36.9^o$$

$$360^o - 36.9^o = 323.1^o$$

*a.* ***x*** = 600, ***y*** = 400, *R* = *?*, *θ* = *?*

b. ***x*** = -0.75, ***y*** = -1.25, *R* = *?*, *θ* = *?*

c. ***x*** = -32, ***y*** = 16, *R* = *?*, *θ* = *?*

d. ***x*** = 0.0065, ***y*** = -0.0090, *R* = *?*, *θ* = *?*

*Part 7: Graphing*

**Graph the following sets of data using proper graphing techniques.**

The first column refers to the *y*-axis and the second column to the *x*-axis

**1.**

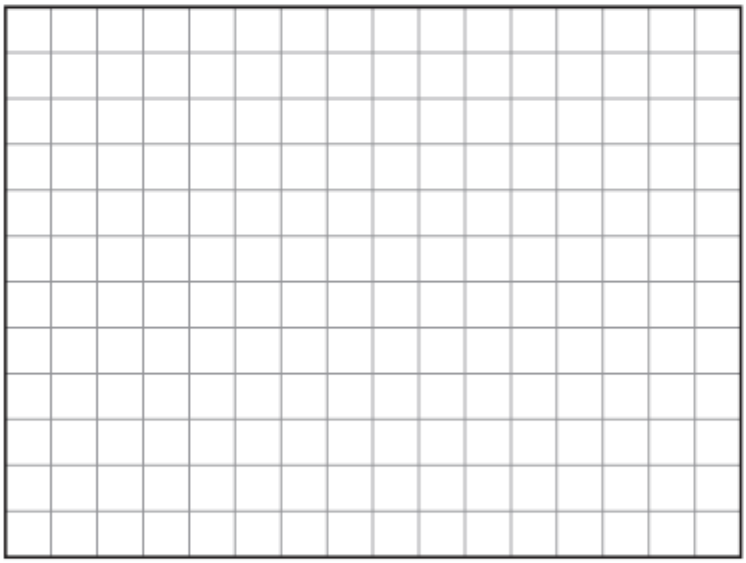

Plot a graph for the following data recorded for an object falling from rest:

| **Velocity** (ft/s) | **Time** (s) |
|---|---|
| 32 | 1 |
| 63 | 2 |
| 97 | 3 |
| 129 | 4 |
| 159 | 5 |
| 192 | 6 |
| 225 | 7 |

**a.** What kind of curve did you obtain?

**b.** What is the relationship between the variables?

**c.** What do you expect the velocity to be after 12 s?

**d.** How much time is required for the object to attain a speed of 300 ft/s?

***Part 8: Conceptual Preview***

QUESTIONS FOR YOU TO THINK ABOUT and *then* RESEARCH…

---

Do your best to answer the following questions after examining the provided videos and links. These concepts are important ideas we will discuss throughout the year.

*Kinematics*

1. A gun is fired parallel to the ground. At the same instant, a bullet of equal size and mass next to the muzzle is released and drops to the ground. Which hits the ground first and why?
   http://www.youtube.com/watch?v=oBdalzRJR5g
   http://phet.colorado.edu/en/simulation/projectile-motion

*Newton's Laws*

2. Why can you exert a greater force on the pedals of a bicycle if you pull up on the handlebars?
   http://ed.ted.com/lessons/joshua-manley-newton-s-3-laws-with-a-bicycle
   http://phet.colorado.edu/en/simulation/ramp-forces-and-motion

*Work and Energy*

3. Consider a fly that is hovering on the inside of your car as you are traveling down the Interstate. Does it have more or less kinetic energy than the car?
   http://ed.ted.com/lessons/how-does-work-work-peter-bohacek
   http://phet.colorado.edu/en/simulation/energy-skate-park

*Momentum and Impulse*

4. Describe why a watermelon will be obliterated when you drop it in a parking lot but will remain intact when dropped from the same height into a pool.
   http://www.youtube.com/watch?v=Hx9TwM4Pmhc
   http://phet.colorado.edu/en/simulation/collision-lab

*Circular Motion and Gravitation*

5. Either for fun or for physics (sometimes you can't tell these apart…) you are swinging a rock attached to a string over your head. Suddenly the string breaks. Describe the new motion of the rock by drawing a picture.
   http://www.youtube.com/watch?v=zN6kCa6xi9k
   http://phet.colorado.edu/en/simulation/balancing-act

To make physics easier, familiarize yourself with some of the bizarre, counterintuitive concepts that we'll be studying this year! A little investment now will have huge payoffs later on!

**Congratulations! You're finished!**

*This course is a wonderful opportunity to grow as a critical thinker, problem solver and great communicator. Don't believe the rumors- it is not impossibly hard. It* ***does*** *require hard work, but so does anything that is worthwhile. You would never expect to win a race if you didn't train. Similarly, you can't expect to do well if you don't train academically. AP Physics is immensely rewarding and exciting, but you do have to take notes, study, and read the book (gasp!). I guarantee that if you do what is asked of you that you will look back to this class with huge sense of satisfaction! I know I can't wait to get started…*

*Let's learn some* ***SCIENCE****!!!*